EQUIVALENT FRACTIONS FRIDAY 5.3.21 ANSWERS

1 Shade the diagrams to help you complete the equivalent fractions.

The first one has been done for you.

a)

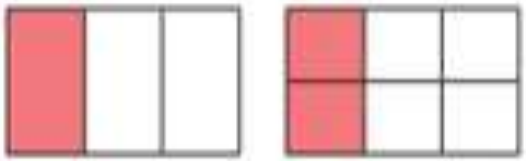

$\frac{1}{3} = \frac{2}{6}$

b)

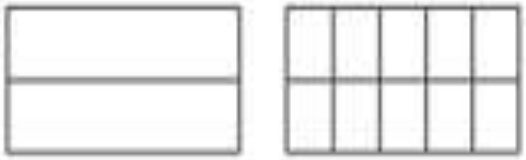

$\frac{1}{2} = \frac{5}{10}$

c)

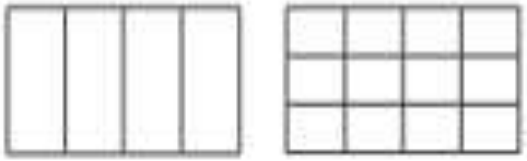

$\frac{1}{4} = \frac{3}{12}$

2

Now make up a question of your own like question 1

Various

3

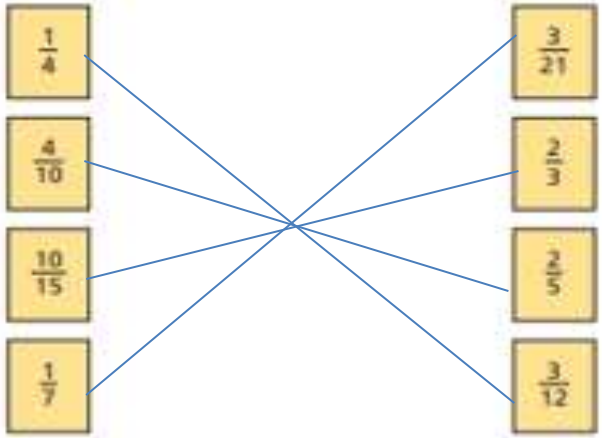

Match the equivalent fractions.

Use these bar models to help you

1/4

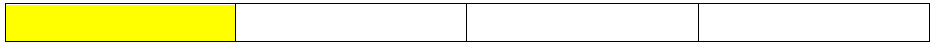

4/10

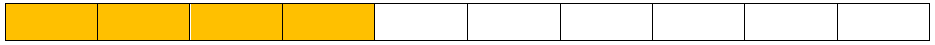

10/15

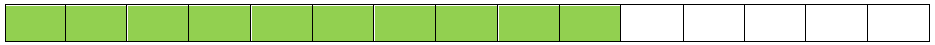

1/7

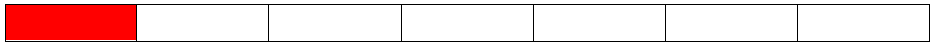